Try to find all the different ways you can make each size hexagon **using copies of one type of block.**

In each box, write the **number of copies** of the **type of block you're using** that you need in order to make the **shape you're making,** or write an **X** if it's **not possible.**

	1x					
Block						
How many?						

	2x					
Block						
How many?						

	3x					
Block						
How many?						

<u>Predictions</u>

	4x					
Block						
How many?						

Don't actually try making this one, just write your predictions!

Try to find all the different ways you can make each size rhombus **using copies of one type of block.**

In each box, write the **number of copies** of the **type of block you're using** that you need in order to make the **shape you're making,** or write an **X** if it's **not possible.**

	1x					
Block						
How many?						

	2x					
Block						
How many?						

	3x					
Block						
How many?						

<u>Predictions</u>

	4x					
Block						
How many?						

Don't actually try making this one, just write your predictions!